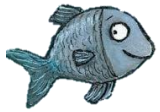

Tiddler has 2 eyes. How many eyes would 7 fish have?

□ × □ = □

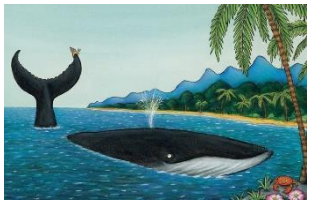

A whale has 4 fins. How many fins would 5 whales have?

□ × □ = □

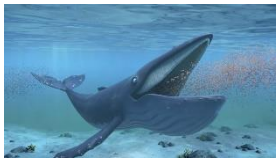

The whale eats 10 fish each day. How many fish will he eat in 5 days?

□ × □ = □

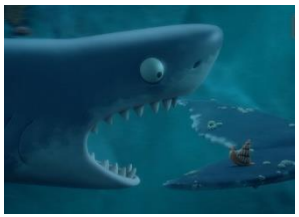

A shark has 6 teeth. How many teeth would 3 sharks have?

□ × □ = □

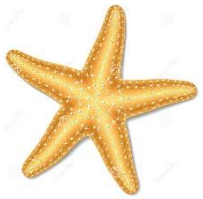

A starfish has 5 arms. How many arms would 7 starfish have?

□ × □ = □

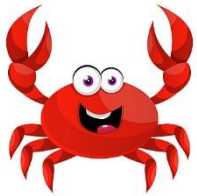

A crab has 8 legs. How many legs would 3 crabs have?

□ × □ = □